Pour le 18/01

CE 1 mathématiques	fiche 1	prénom date	n°

Ecris l'opération sous forme d'addition.

1

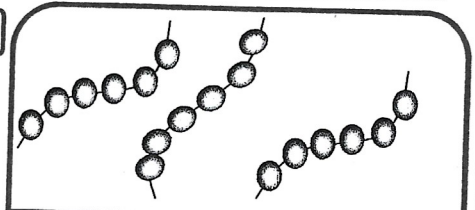

.....=.....

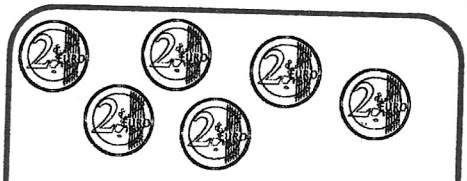

.....=.....

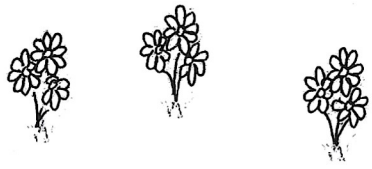

.....=.....

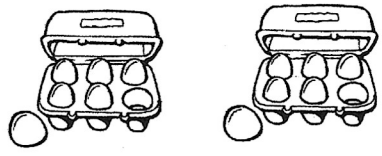

.....=.....

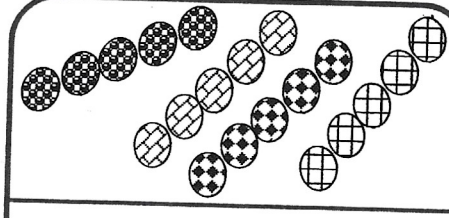

.....=.....

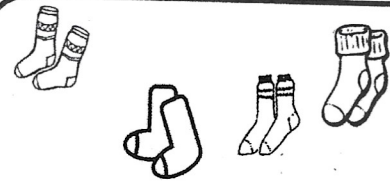

.....=.....

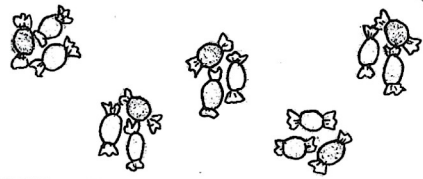

.....=.....

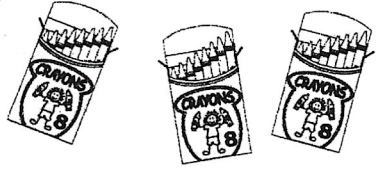

.....=.....